Name _____

Practice Video Tools Games

Additional Practice 5-1

Use Patterns and Mental Math to Divide

Another Look!

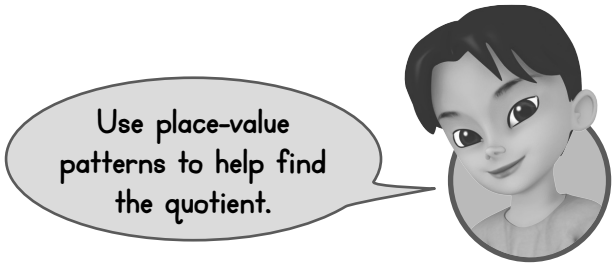

A school spends $12,000 on 20 new computers. Each computer costs the same amount. How much does each computer cost?

Find a basic fact, and then use patterns.

A basic fact that can be used for 12,000 ÷ 20 is 12 ÷ 2 = 6.

120 ÷ 20 = 6
1,200 ÷ 20 = 60
12,000 ÷ 20 = 600

Multiply to check: 600 × 20 = 12,000

Each computer costs $600.

Leveled Practice In **1–16**, use mental math to help solve.

1. 720 ÷ 90 = 72 tens ÷ 9 tens = 8

2. 4,800 ÷ 60 = 480 tens ÷ 6 tens = 80

3. 1,200 ÷ 30 = 120 tens ÷ 3 tens = 40

4. 25,000 ÷ 50 = 2,500 tens ÷ 5 tens = 500

5. 320 ÷ 40
8

6. 9,000 ÷ 30
300

7. 1,800 ÷ 90
20

8. 2,000 ÷ 40
50

9. 24,000 ÷ 80
300

10. 32,000 ÷ 40
800

11. 3,600 ÷ 90
40

12. 40,000 ÷ 50
800

13. 42,000 ÷ 60
700

14. 5,400 ÷ 60
90

15. 49,000 ÷ 70
700

16. 56,000 ÷ 80
700

17. A carton of staples has 50 packages. The carton contains 25,000 staples in all. Each package has an equal number of staples. How many staples are in each package? Explain how to use a basic fact to find the answer.

500 staples; 25 ÷ 5 = 5. Then use a pattern. 2,500 ÷ 5 = 500, so 25,000 ÷ 50 = 500.

18. A club collected $3,472 to buy computers. If each computer costs $680, estimate the number of computers that the club can buy. Explain.

About 5 computers; round each number to the nearest hundred. 3,472 rounds to 3,500. 680 rounds to 700. Divide: 3,500 ÷ 700 = 5

19.

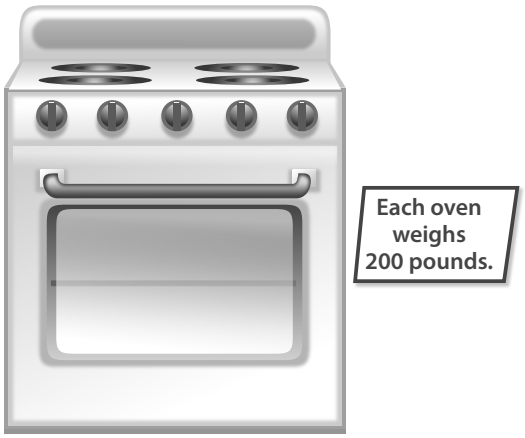

Higher Order Thinking A railroad car container can hold 42,000 pounds. Mr. Evans wants to ship 90 ovens and some freezers in the same container. If each freezer weighs 600 pounds, how many freezers could be shipped in the container? Explain.

40 freezers; 90 × 200 lb = 18,000 lb; 42,000 lb − 18,000 lb = 24,000 lb; 24,000 lb ÷ 600 lb = 40

20.

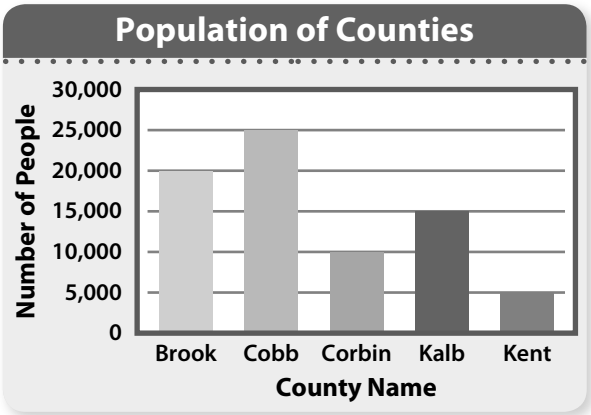

Critique Reasoning There are 50 communities in Kalb County. Each community has about the same number of people. Marty estimates there are about 300 people living in each community. Is his estimate reasonable? Justify your answer.

Yes; Sample answer: The graph shows that Kalb County has 15,000 people. 15,000 ÷ 50 = 300

Assessment Practice

21. Which is 2,000 divided by 50?

Ⓐ 4
Ⓑ 40
Ⓒ 400
Ⓓ 4,000

22. Which expression has a quotient of 400?

Ⓐ 800 ÷ 2
Ⓑ 8,000 ÷ 2
Ⓒ 8,000 ÷ 20
Ⓓ 80,000 ÷ 20

Copyright © Savvas Learning Company LLC. All Rights Reserved.