Name _____

Video Practice Tools Games

Additional Practice 1-5
Compare Decimals

Another Look!

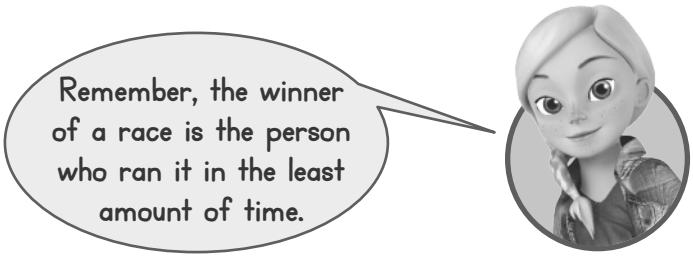

Amanda completed a race in 8.016 minutes. Liz's time was 7.03 minutes, and Steve's time was 8.16 minutes. Order the times from least to greatest.
Who won the race?

Write the numbers, lining up the decimal points. Start at the left. Compare digits of the same place value.	Write the remaining numbers, lining up the decimal points. Start at the left. Compare.	
8.016 7.03 8.16	8.016 8.16	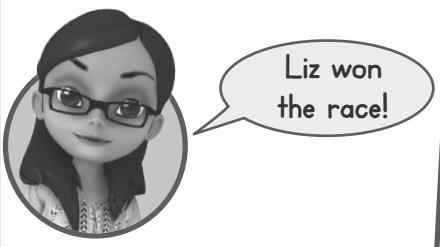
7.03 is the least.	8.16 is greater than 8.016.	7.03, 8.016, 8.16

1. Order the speeds from least to greatest.

2. Driver D had a speed between Driver A and Driver C. Write a possible speed for Driver D.

DATA

Driver	Average Speed (mph)
Driver A	145.155
Driver B	145.827
Driver C	144.809

In **3–8**, write >, <. or = for each ◯.

3. 7.539 ◯ 7.344 **4.** 9.202 ◯ 9.209 **5.** 0.75 ◯ 0.750

6. 4.953 ◯ 4.951 **7.** 1.403 ◯ 1.4 **8.** 3.074 ◯ 3.740

In **9–12**, order from greatest to least.

9. 9.129, 9.37, 9.3, 9.219

10. 0.012, 0.100, 0.001, 0.101

11. 5.132, 5.123, 5.312, 5.231

12. 62.905, 62.833, 62.950, 62.383

13.

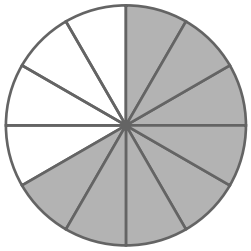

Write three different fractions that each match the shaded part of the drawing.

14.

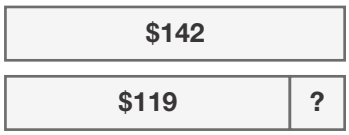

The total cost to stay one night at Sleepy Head Motel is $119 without breakfast and $142 with breakfast included. What is the difference in the cost for a one-night stay with and without breakfast?

15. **Make Sense and Persevere** Tanya bought the least expensive brand of dog food. Eddie bought the most expensive brand of dog food. Which brand did each person buy?

DATA

Dog Food Sale

Brand	Price per bag
A	$12.49
B	$11.55
C	$12.09
D	$11.59

16. Why can it help to line up the decimal points before comparing and ordering numbers with decimals?

17. **Higher Order Thinking** The heights of four boys measured 152.0 cm, 150.75 cm, 149.5 cm, and 149.25 cm. Bradley is the tallest. Calvin is taller than Josh, but shorter than Mark. Josh is the shortest. What is Mark's height?

Assessment Practice

18. Which statements correctly compare two numbers?

- ☐ 28.435 < 28.431
- ☐ 28.404 < 28.342
- ☐ 28.430 < 28.431
- ☐ 28.431 > 28.419
- ☐ 28.42 > 28.404

19. Michael averaged 22.075 points per game. Which numbers make the statement true?

☐ < 22.075

- ☐ 21.9
- ☐ 22.08
- ☐ 23.06
- ☐ 22.07
- ☐ 22.079

© Pearson Education, Inc. 5