1-6 Practice

Relations

1.

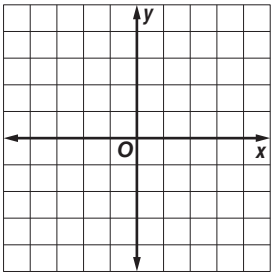

Express {(4, 3), (−1, 4), (3, −2), (−2, 1)} as a table, a graph, and a mapping. Then determine the domain and range.

Describe what is happening in each graph.

2.

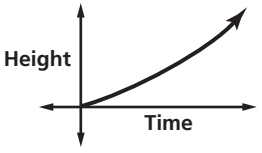

The graph below represents the height of a tsunami as it travels across an ocean.

3.

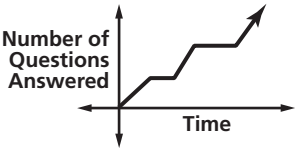

The graph below represents a student taking an exam.

Express the relation shown in each table, mapping, or graph as a set of ordered pairs.

4.

X	Y
0	9
−8	3
2	−6
1	4

5.

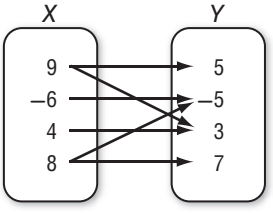

6.

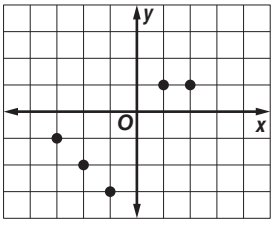

7.

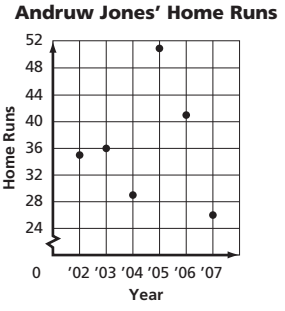

BASEBALL The graph shows the number of home runs hit by Andruw Jones of the Atlanta Braves. Express the relation as a set of ordered pairs. Then describe the domain and range.

Copyright © Glencoe/McGraw-Hill, a division of The McGraw-Hill Companies, Inc.