Graphing an Exponential and its Inverse Practice Problems

Graph each exponential and its inverse.

1. $3^{x+1} - 2$
2. $4^{x-2} - 1$
3. $2^{x-3} + 1$
4. $5^{x-1} + 1$

Answers to Graphing an Exponential and its Inverse Practice Problems

1.

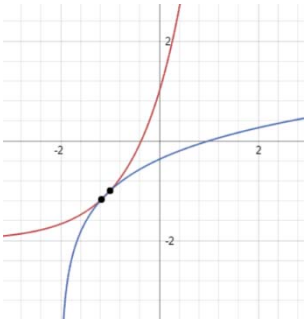

2.

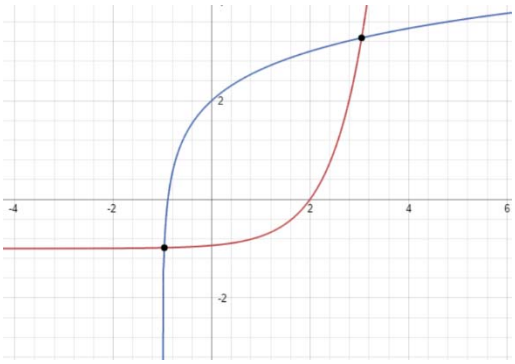

3.

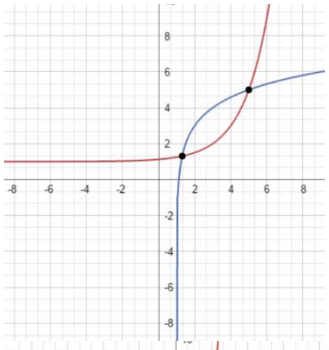

4.

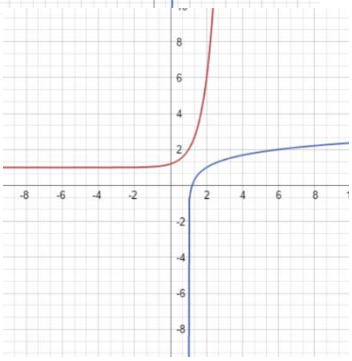